SUBTRACTION

Name: _____

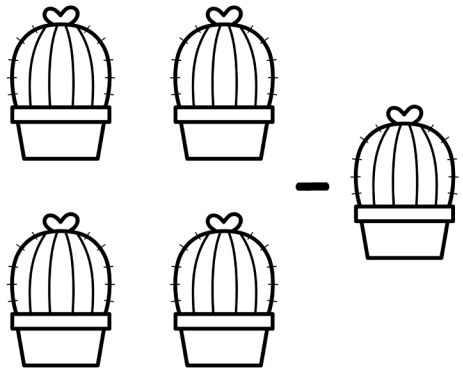

4 - 1 = ☐

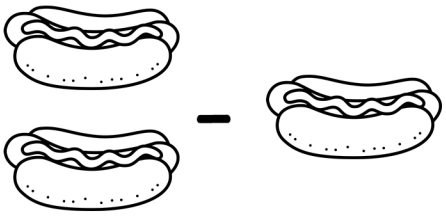

2 - 1 = ☐

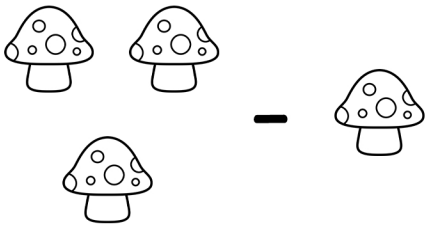

3 - 1 = ☐

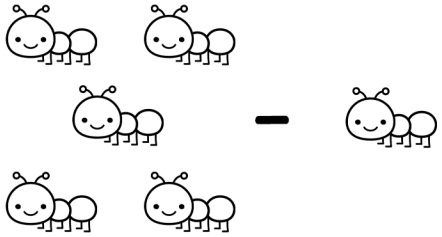

5 - 1 = ☐

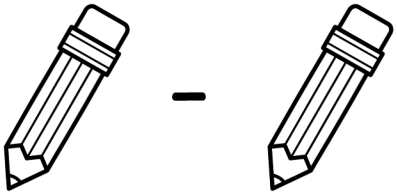

1 - 1 = ☐

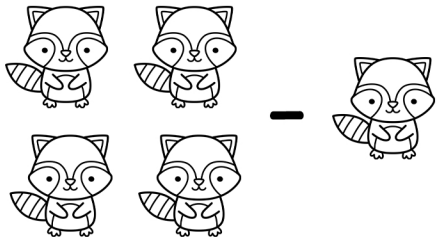

4 - 1 = ☐

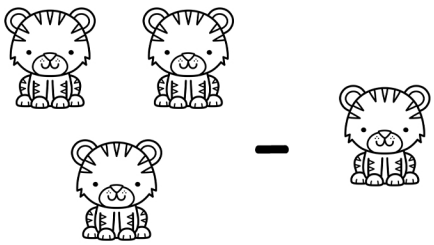

3 - 1 = ☐

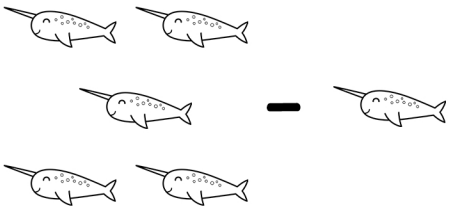

5 - 1 = ☐

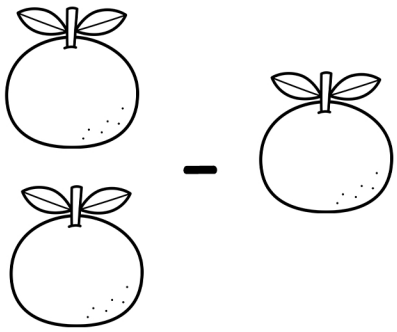

2 - 1 = ☐

©KindergartenMom.com ©Bunny on a Cloud