ADDITION

Name: _____

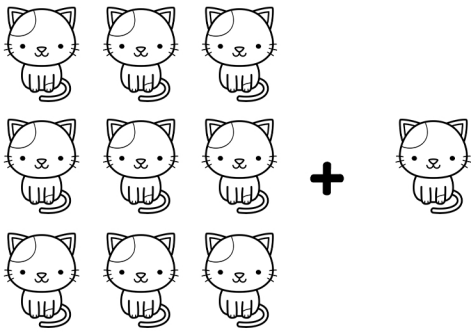

9 + 1 = ☐

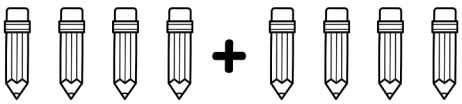

4 + 4 = ☐

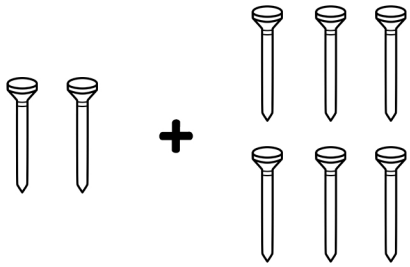

2 + 6 = ☐

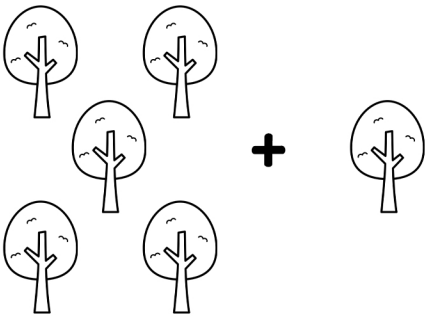

5 + 1 = ☐

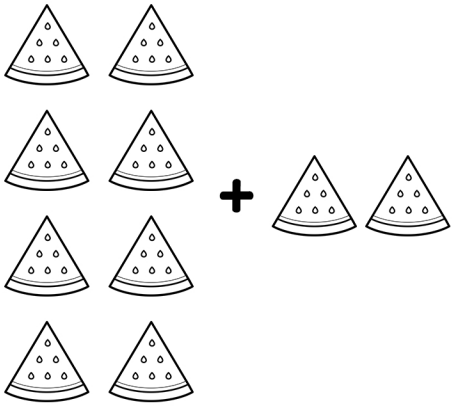

8 + 2 = ☐

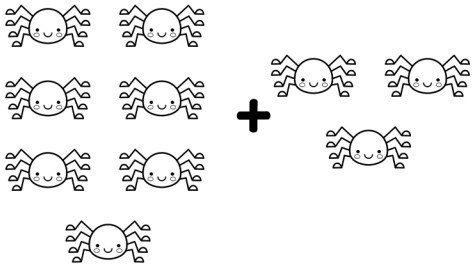

7 + 3 = ☐

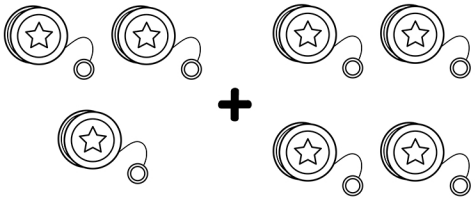

3 + 4 = ☐

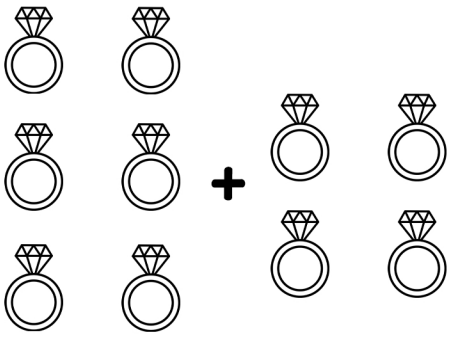

6 + 4 = ☐

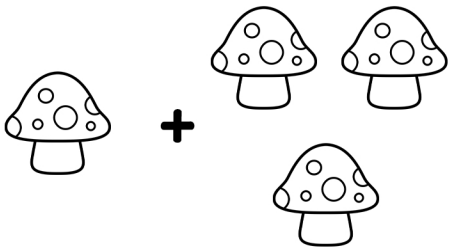

1 + 3 = ☐

©KindergartenMom.com ©Bunny on a Cloud